Übungsblatt – Strukturisomerie II

Benenne die folgenden Moleküle und notiere die Summenformel

Strukturformel	IUPAC-Name	Summen-formel
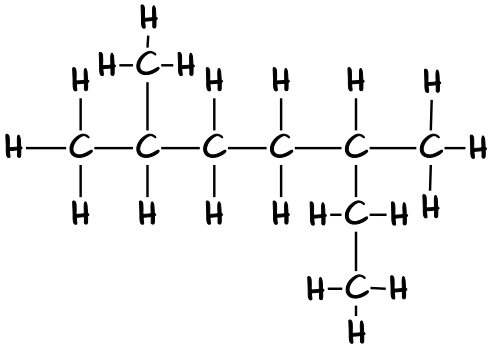		
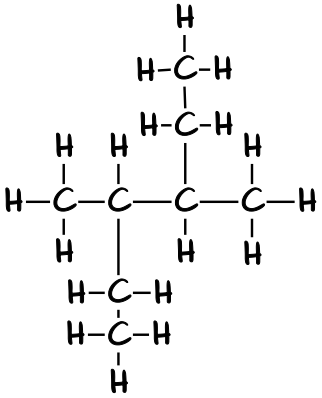		
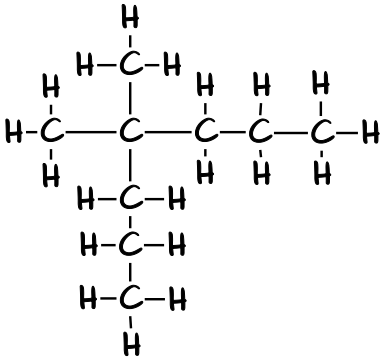		
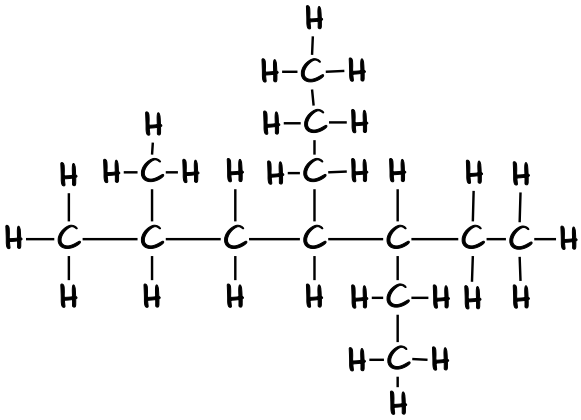		

Übungsblatt – Strukturisomerie II – Lösung

Benenne die folgenden Moleküle und notiere die Summenformel

Strukturformel	IUPAC-Name	Summen-formel
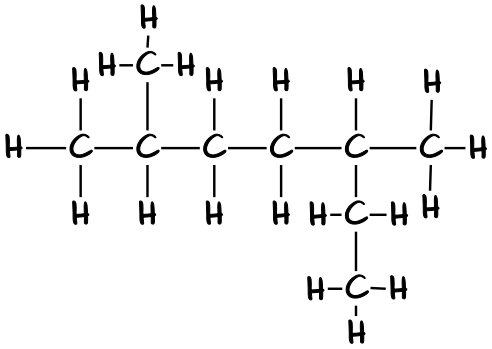	2,5-Dimethylheptan	C_9H_{20}
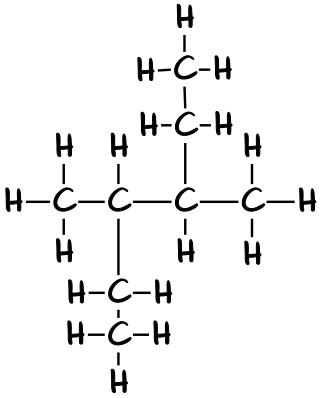	3,4-Dimethylhexan	C_8H_{18}
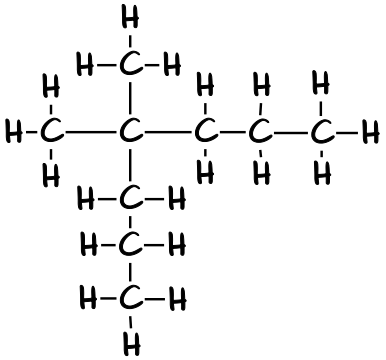	4,4-Diethylheptan	C_9H_{20}
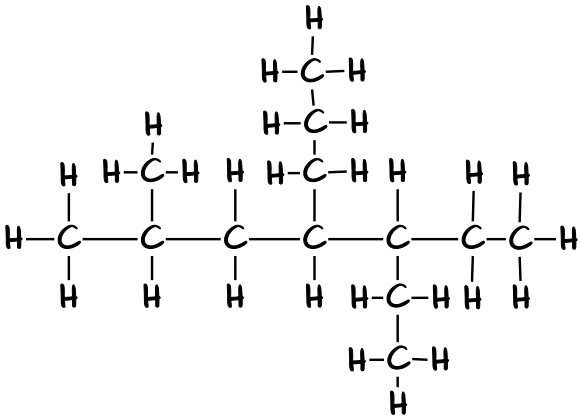	5-Ethyl-2-Methyl-4-Propylheptan	$C_{13}H_{28}$